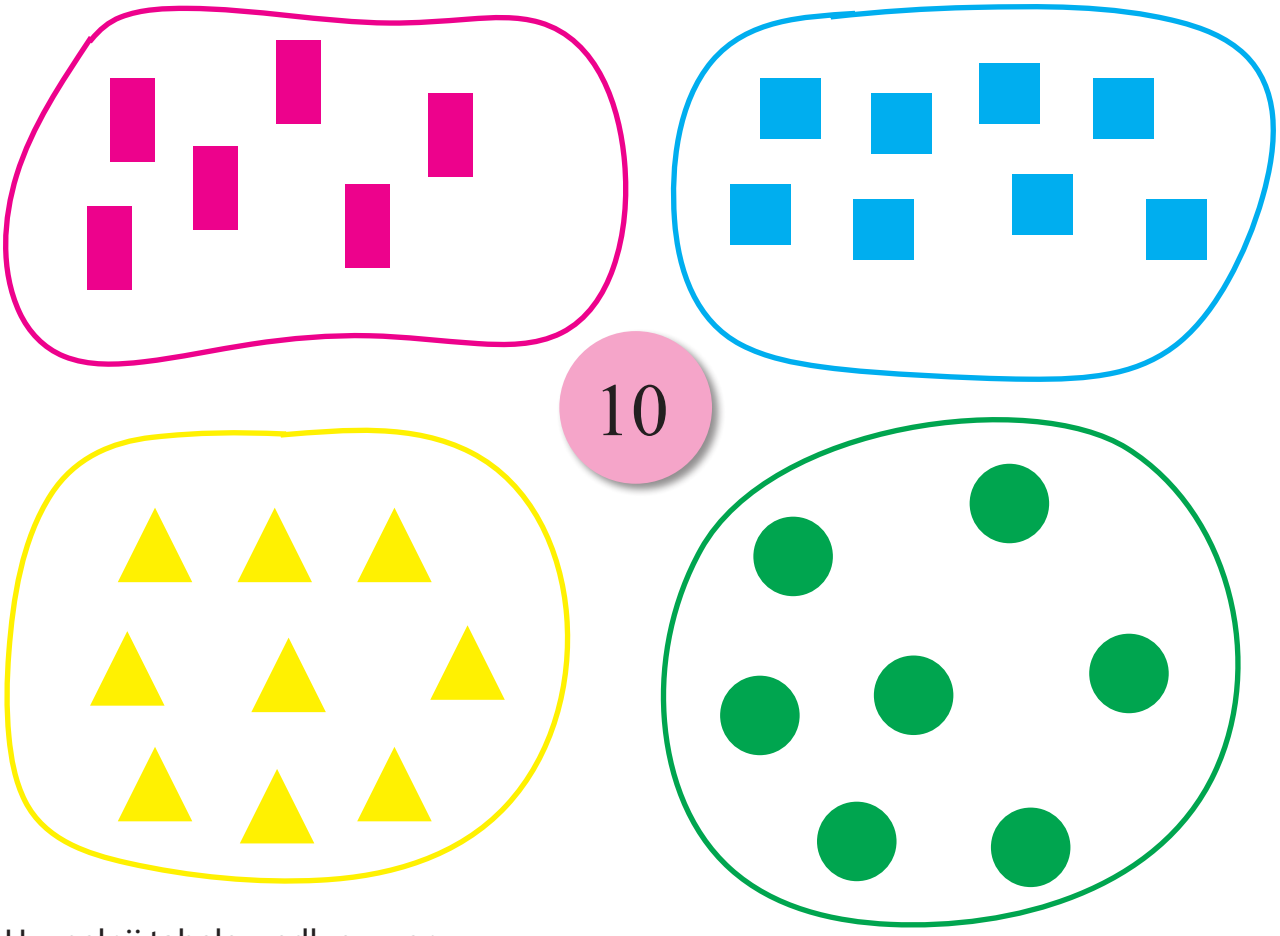

- Uzupełnij figury w pętlach tak, aby w każdej było ich 10.

- Uzupełnij tabelę według wzoru.

	10	9	8	7
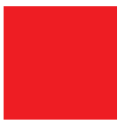	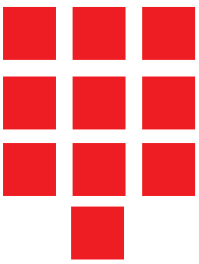			
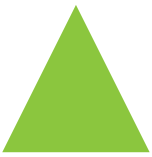				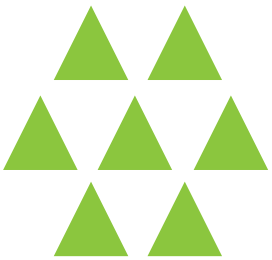